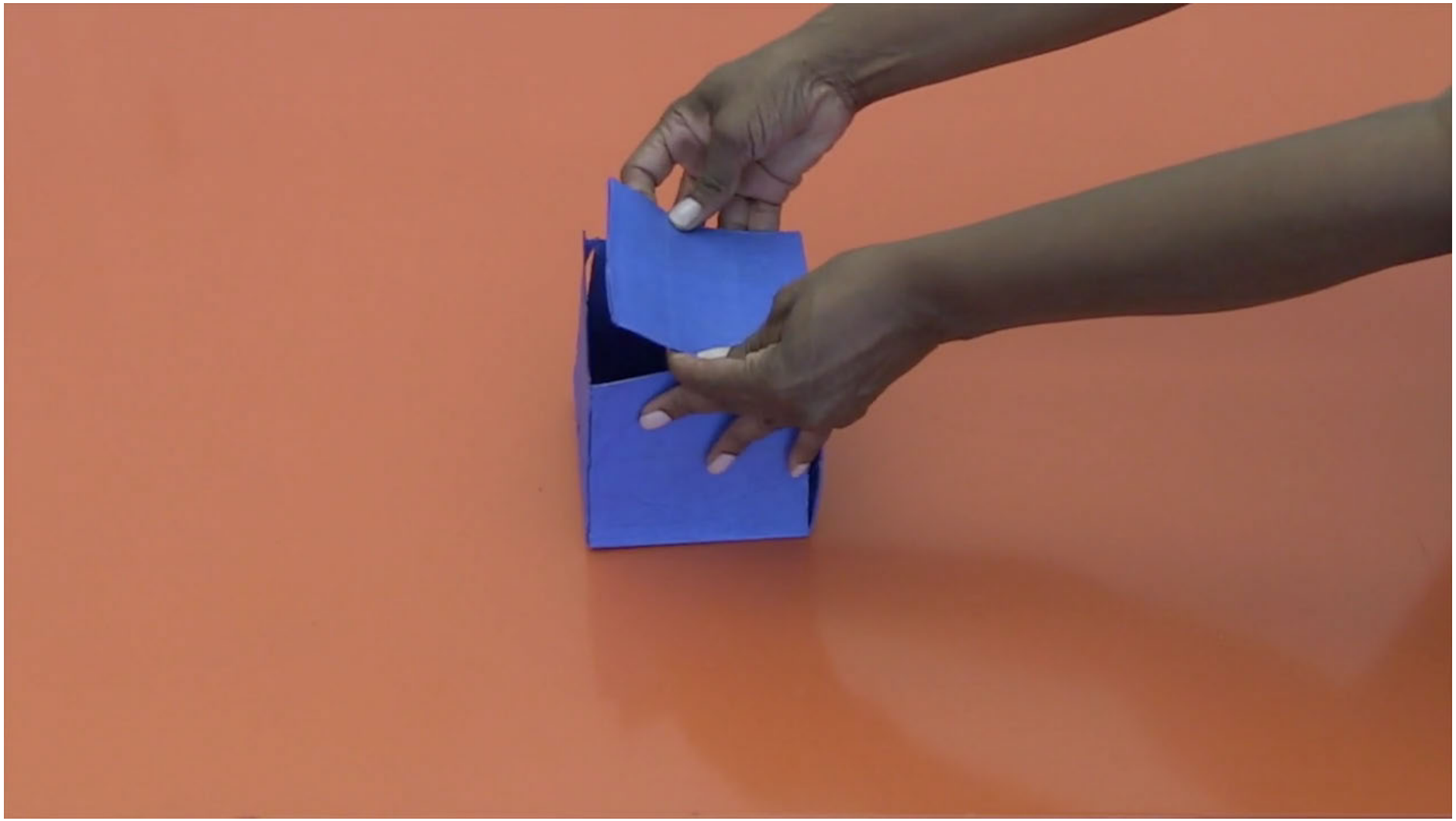

Poster Problems - Knowing Nets Slide #1

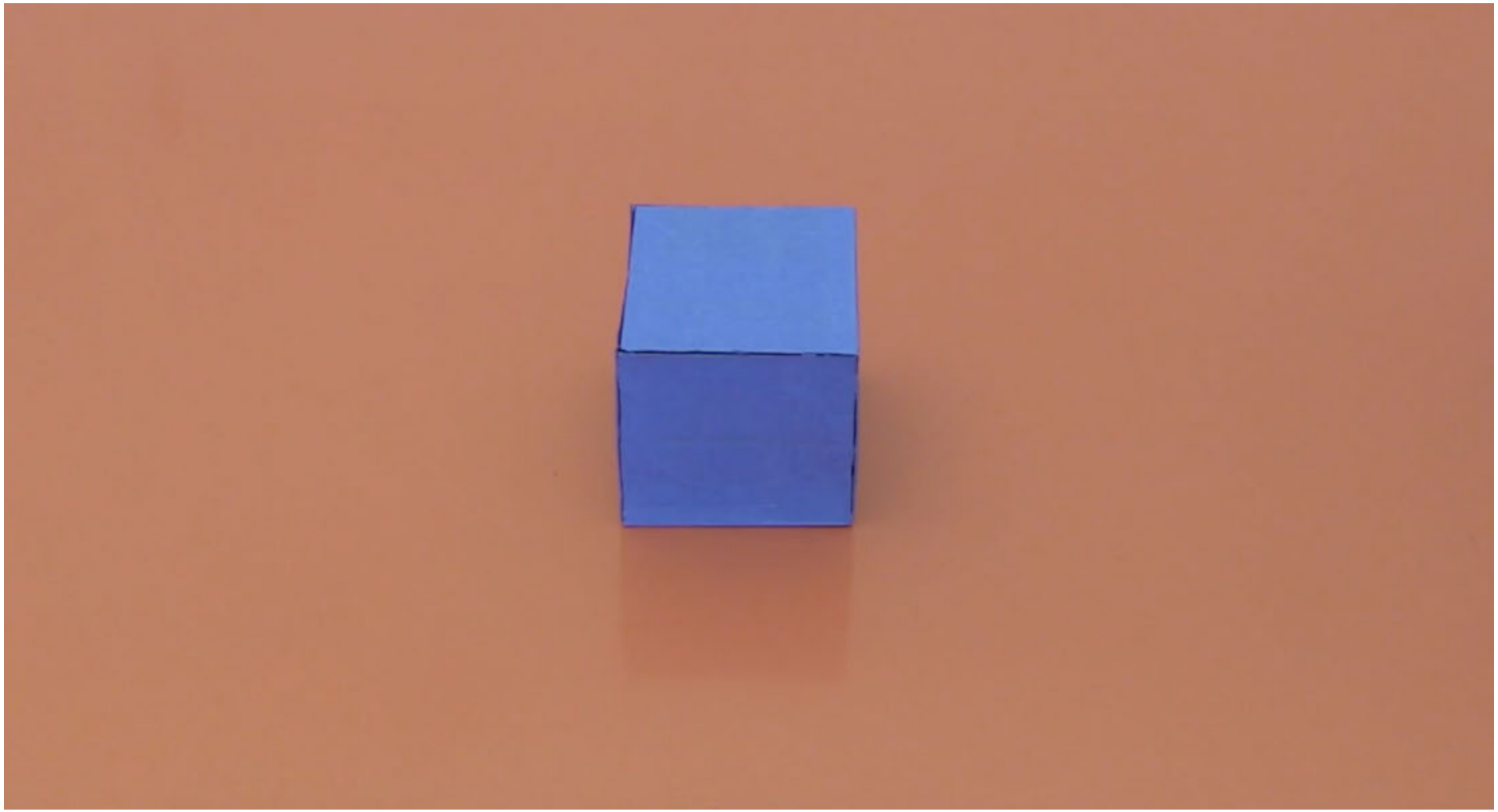

Poster Problems - Knowing Nets Slide #2

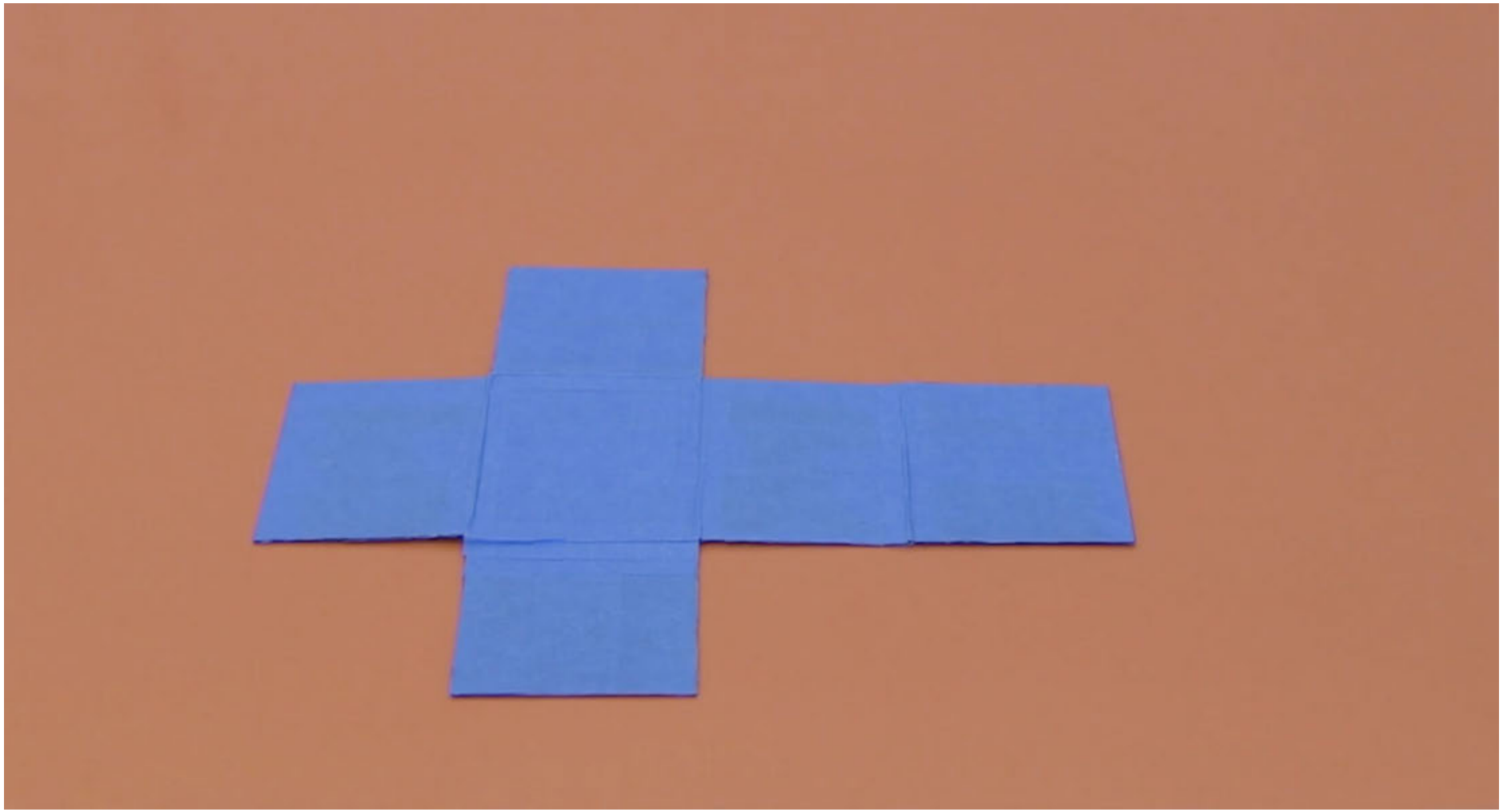

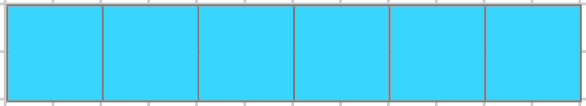

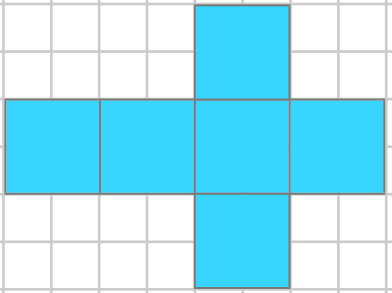

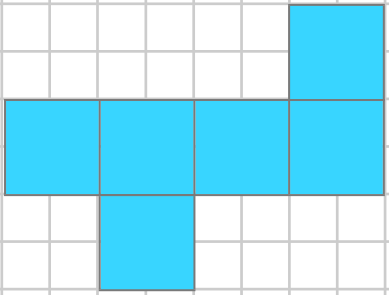

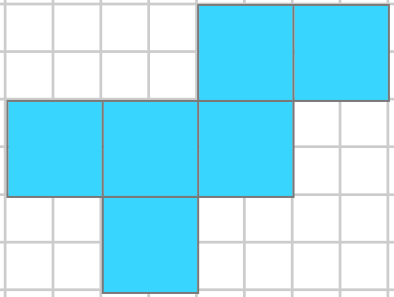

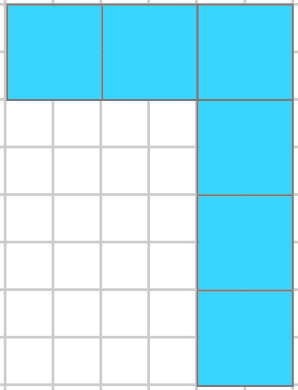

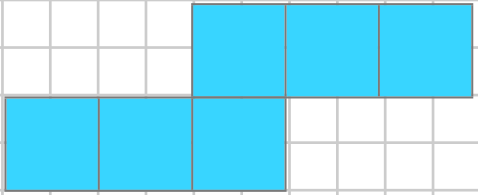

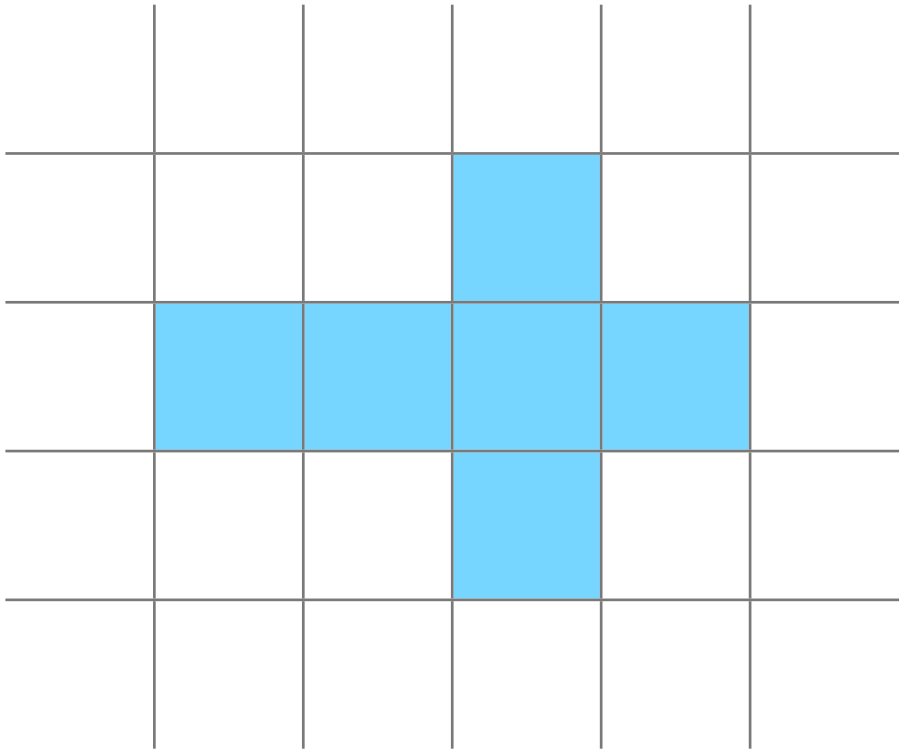

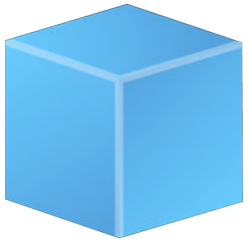

Net or Not?

Emile has a job as a box designer. He is looking at possible nets for a new cube-shaped box. Some of these nets will form a cube and some will not. Identify which of the following nets will make a cube.

For those that will not work, explain why not. For those that will, try to label all corresponding edges.