Student Name: _____

Toothpick Patterns

Handout

Design Number	Toothpick Pattern	# Toothpicks	# Squares
1	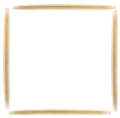	4	1
2	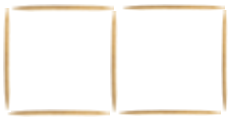		
3	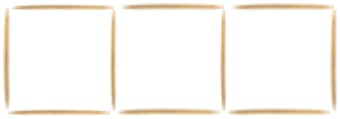		
4			
5			

1. Draw designs #4 and #5. How many toothpicks would you need to create the *fourth* and *fifth* design?

2. Complete the table for each design.

3. Do you see any patterns? If so, describe them.

SERP 2014 http://math.serpmedia.org/diagnostic_teaching/